Prénom: _____

La folie des maths!

1

17 b

−

2

+ b7

31

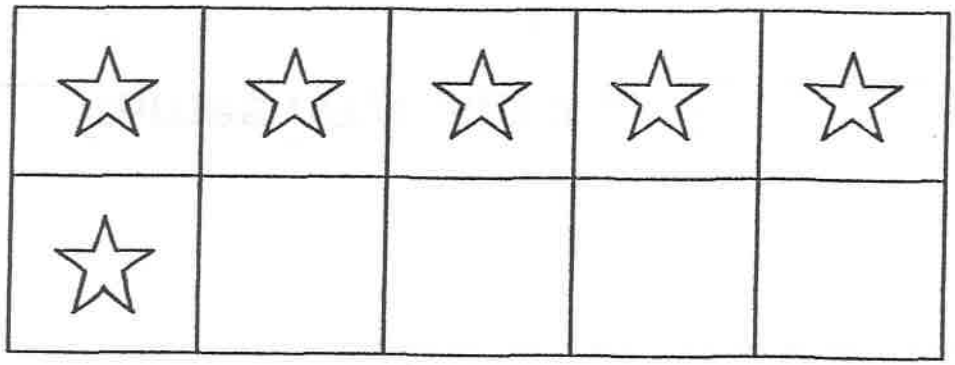

How many frames have stars and how many are empty?

_____ frames have stars and _____ are empty.

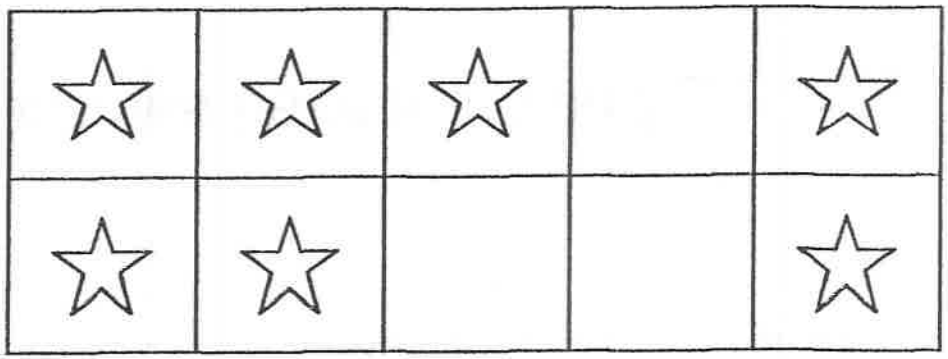

How many frames have stars and how many are empty?

_____ frames have stars and _____ are empty.

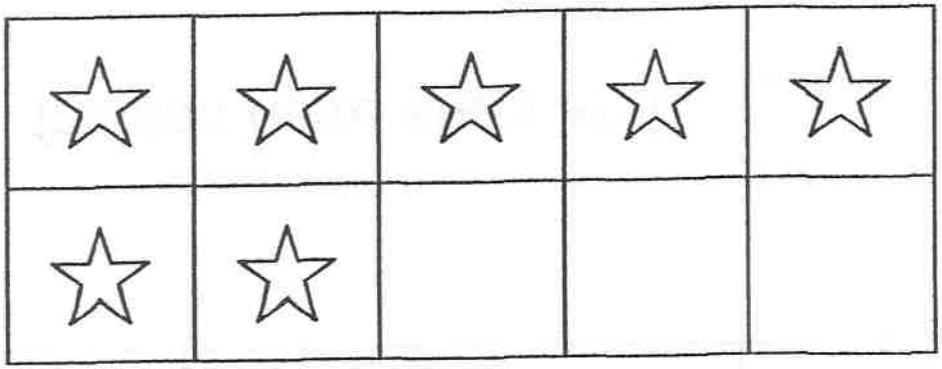

How many frames have stars and how many are empty?

_____ frames have stars and _____ are empty.

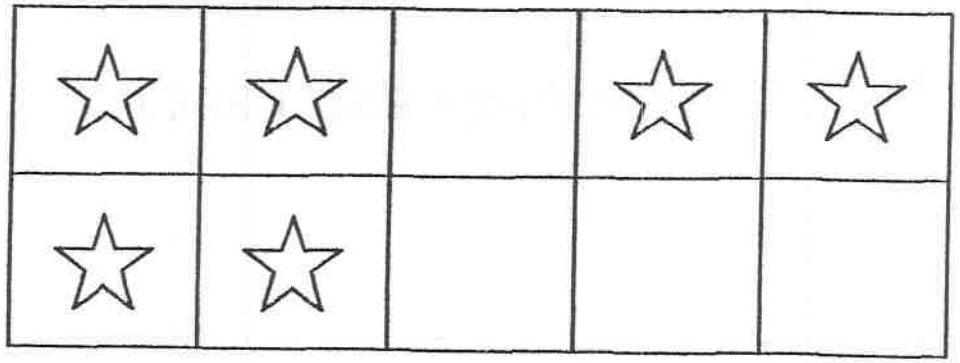

How many frames have stars and how many are empty?

_____ frames have stars and _____ are empty.

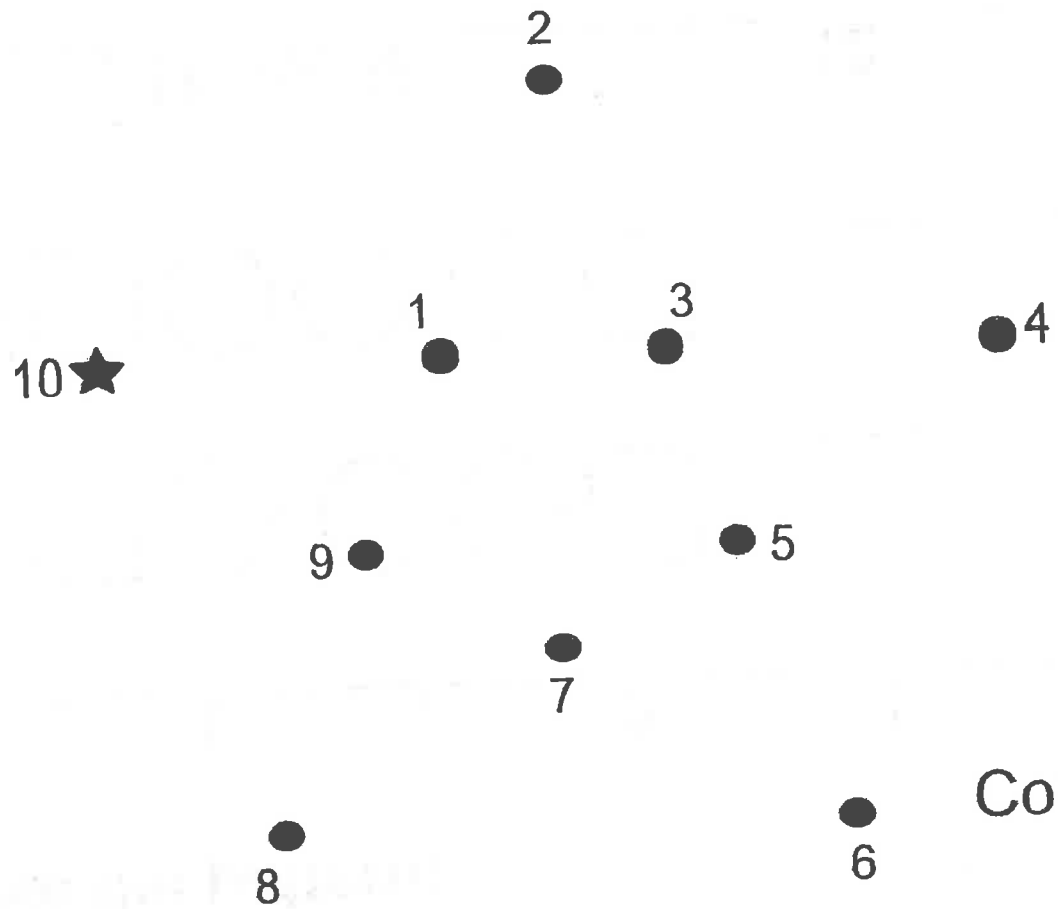

Connect the dots counting backwards from 10:

Color when done

Complete the patterns:

10, 9, 8, _____, 6, _____, _____, 3, _____, 1, _____

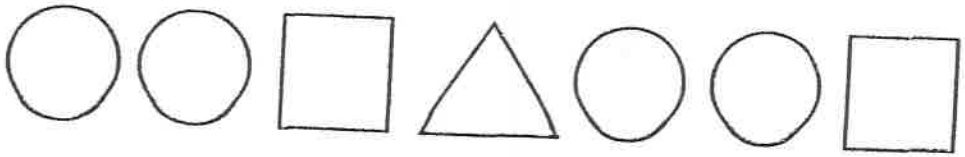

_____ _____ _____

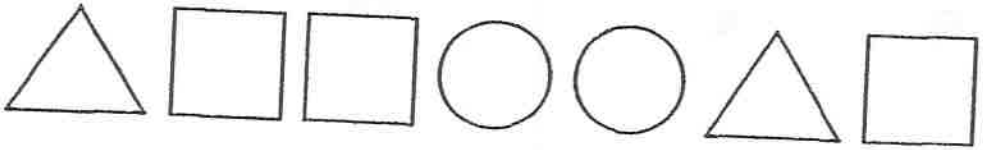

_____ _____ _____

20, 19, _____, 17, 16, 15, _____, _____, 12, _____, _____, 9

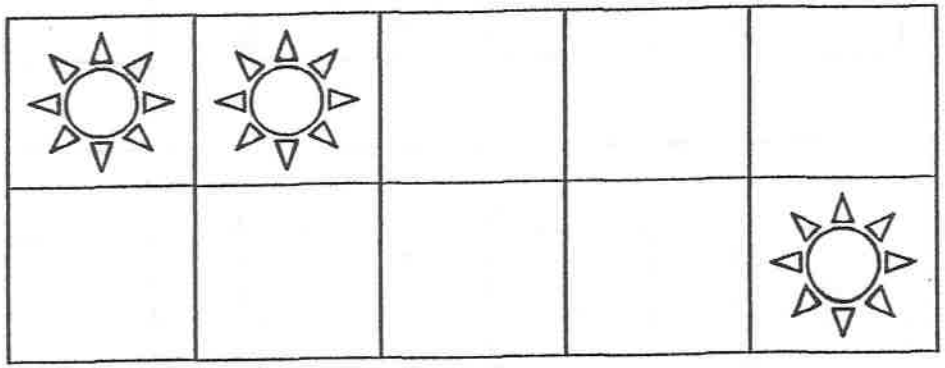

How many frames have suns and how many are empty?

_____ frames have suns and _____ are empty.

Complete the number sequence:

6	5	4	3			
			5	6	7	8
9	8	7				

easy

Letter Sudoku: mnop

This is a Sudoku puzzle!
To play, fill in each blank square with the correct letter.
Remember: The letters **m**, **n**, **o**, and **p** each must appear only once in each row, column, and block.

	p	n	
n	o	m	p
	m	o	
o	n	p	m

er bonds.

Topic 3: Addiiion Within 10

1. Complete the number sentence.

(a)

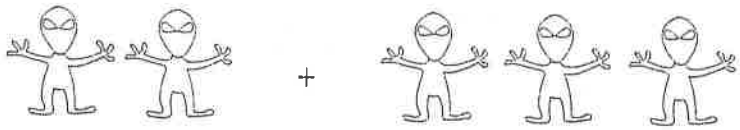

[ ] + 3 = [ ]

(b)

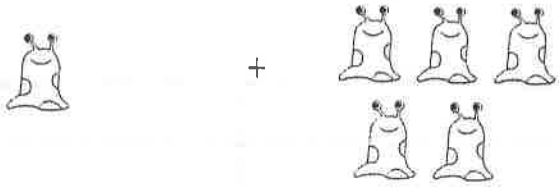

1 + [ ] = [ ]

(c)

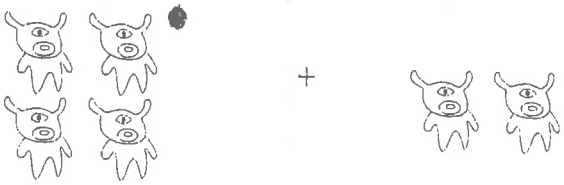

[ ] + 2 = [ ]

(d)

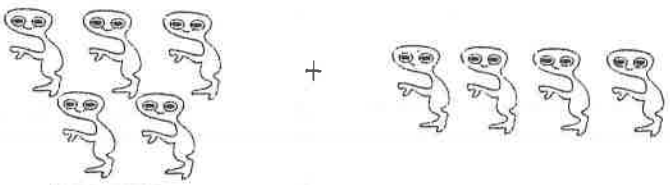

5 + [ ] = [ ]

(e)

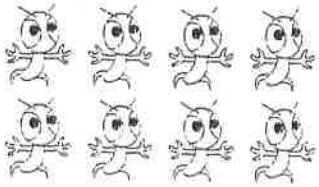

[ ] + 8 = [ ]

Kindergarten Math Madness

Answer these story problems:

26) Mme Elise has 5 cookies. Mme Michele gives her 2 more cookies. How many cookies does Mme Elise have in all?

_____ cookies

27) Mme Elise has 3 boys and 6 girls at carpool. How many students does she have all together at carpool?

_____ students

28) There are 5 frogs in a pond. 2 more jump into the pond. How many frogs are in the pond all together?

_____ frogs

29) You have 4 cookies. Mme Elise eats 3 of your cookies. How many cookies do you have left?

_____ cookies

30) Mme Elise has 6 basketballs. She gives away 4 to her students. How many basketballs does Mme Elise have?

_____ basketballs

31) There are 7 ducks in a pond. 5 ducks fly away. How many ducks are left?

_____ ducks

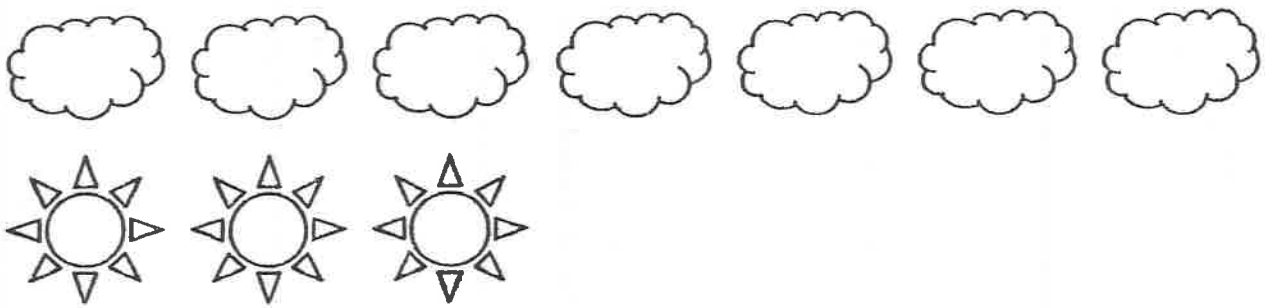

Compare the suns with the clouds

How many clouds are there? _____

How many suns are there? _____

How many more clouds are there than suns? _____

WHAT BIG TEETH YOU HAVE!

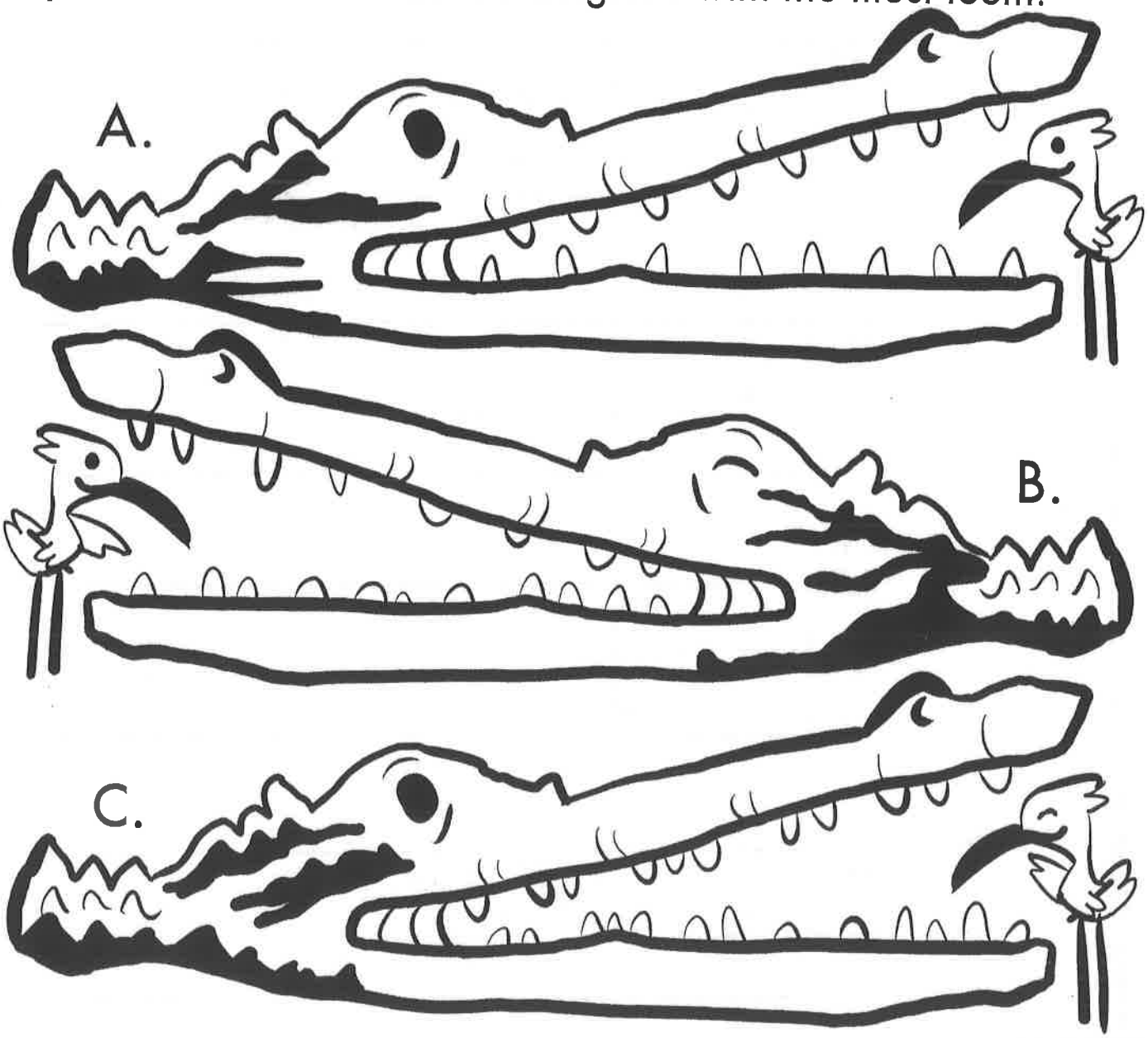

Stacy the Dentist has serveral patients. A few of them are alligators. She has always wondered which one of them has the most teeth. Help Stacy count their teeth. Write down how many they have and then circle the alligator with the most teeth.

ANSWERS: C. 24

education.com

Copyright © 2015 Education.com LLC All Rights Reserved

6. Draw more of the same picture to make up the number in each box.

(a)

4	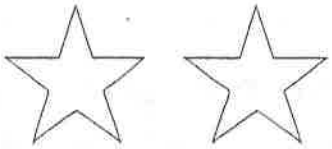

(b)

7	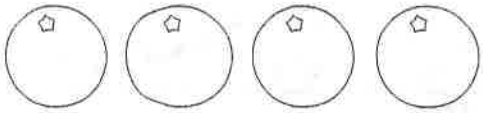

(c)

9	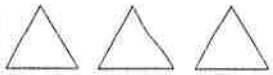

(d)

6	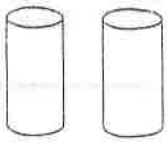

(e)

10	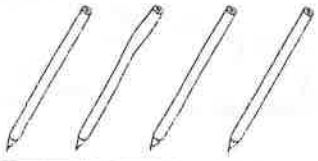

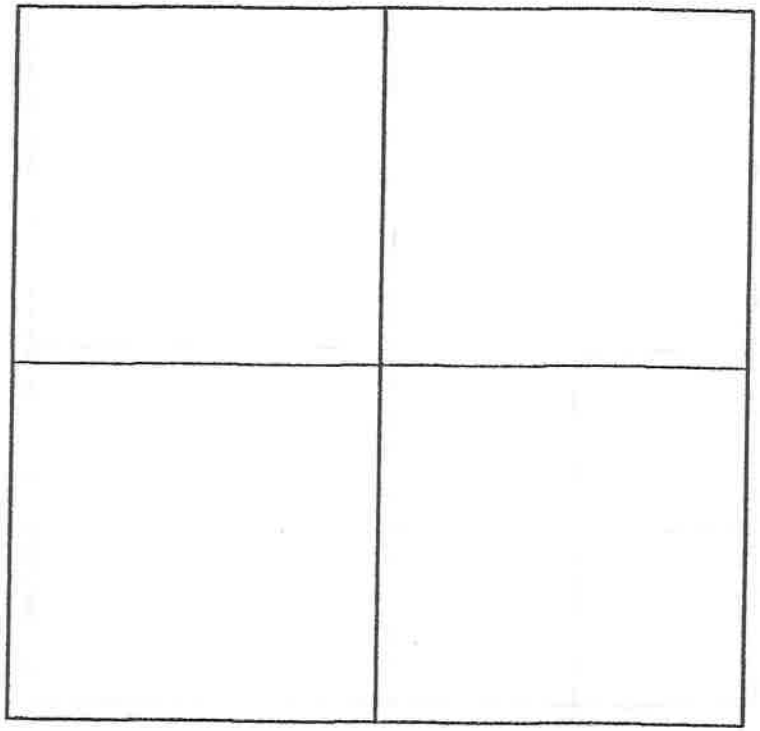

How many squares are there?

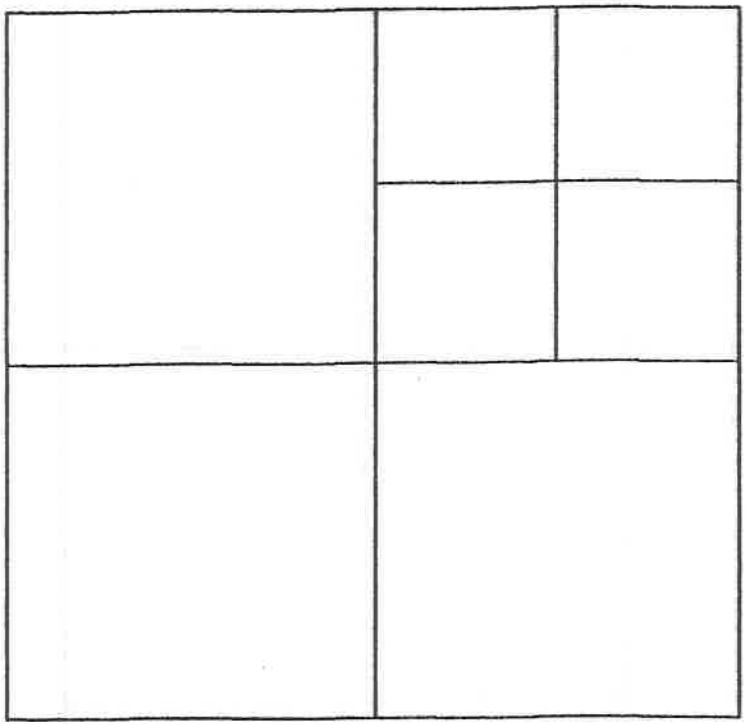

How many squares are there now?

easy

Zoo Sudoku

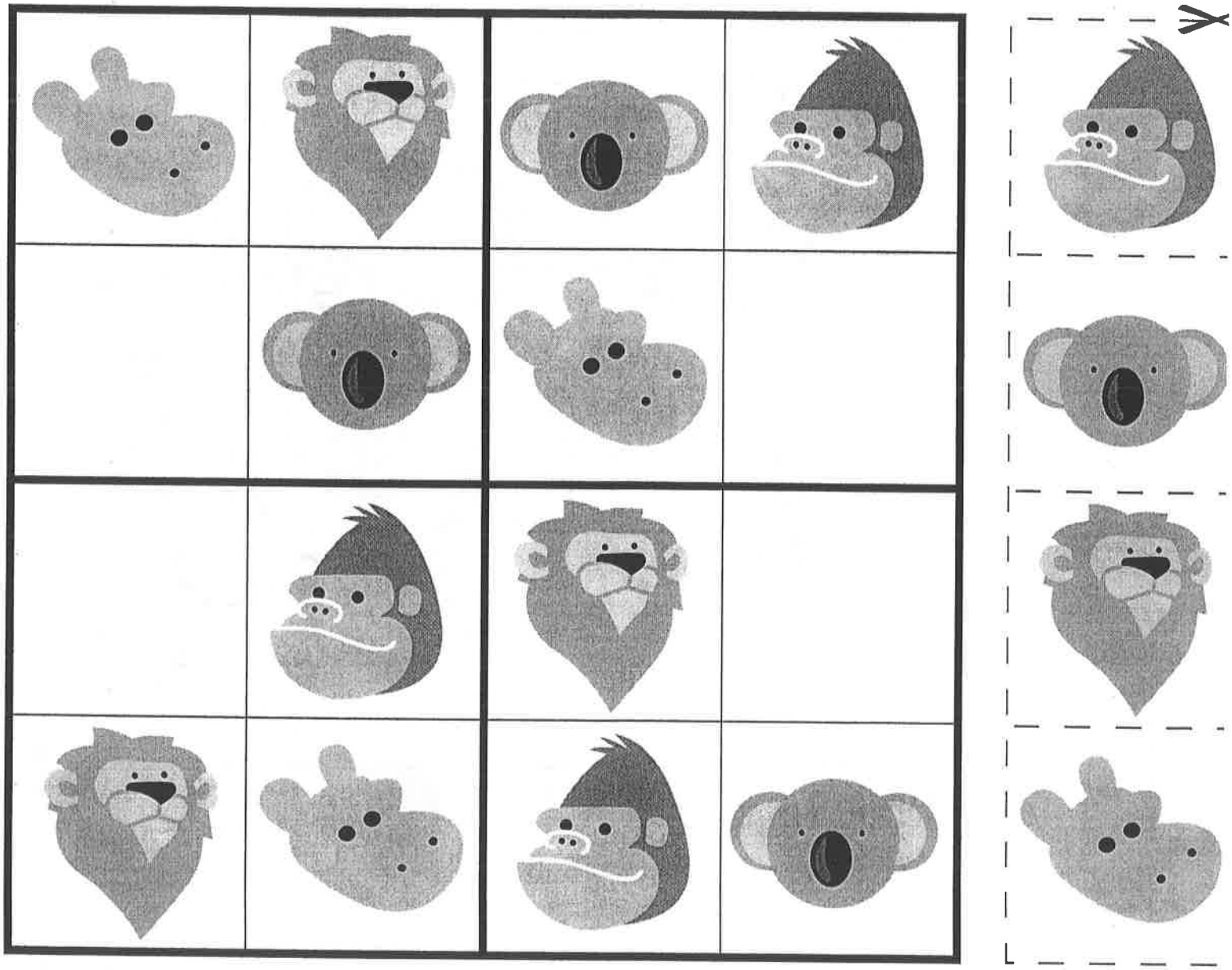

This is a Sudoku puzzle!
To play, cut out the pictures and glue each one in the correct square. Remember: The lion, gorilla, hippopotamus, and koala must appear only once in each row, column, and block.

2.

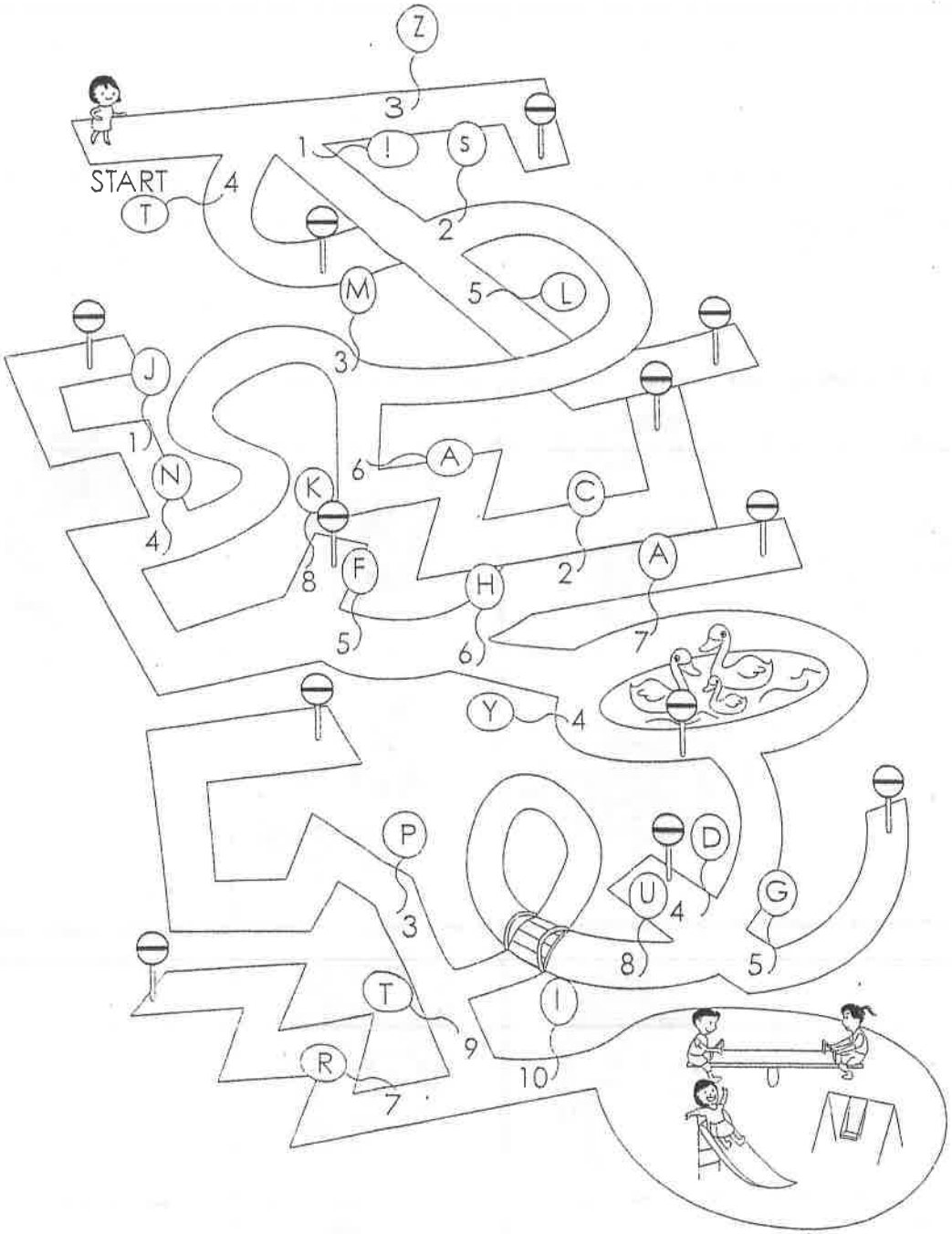

Follow the path, counting from 0 to 10. Pick up the balloons together with the numbers. Then, complete the word puzzle at the bottom of the page.

3	7	9	6		10	2		5	8	4	1

Going to School Maze

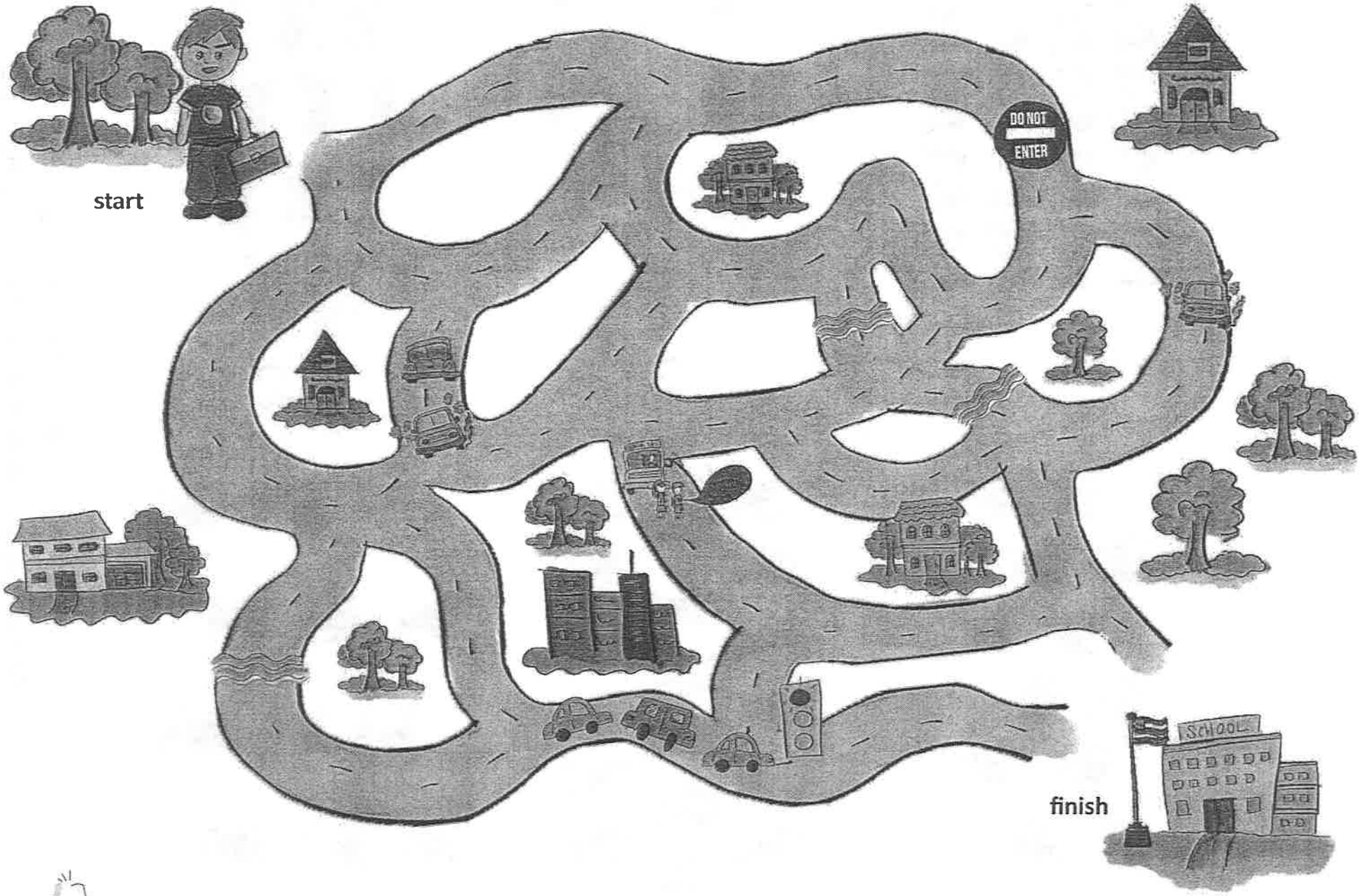

Help Hank get to school!
Trace the fastest route to get to school.

education.com Copyright © 2013-2014 by Education.com

How many insects do you see? Circle the group that has more insects inside!

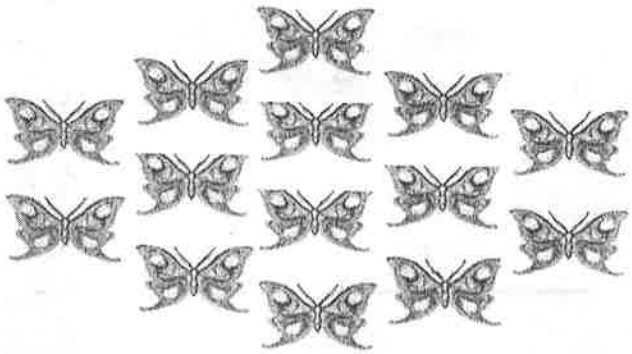

OR

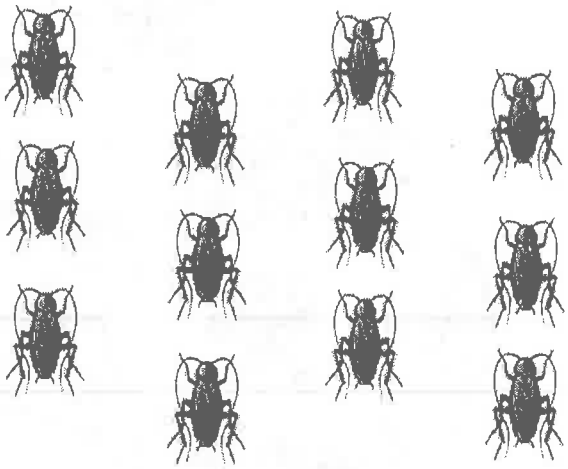

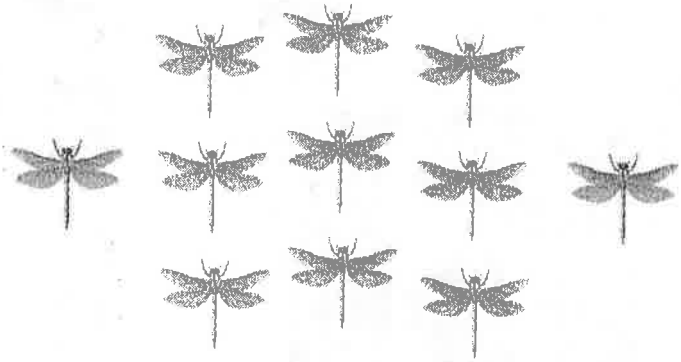

OR

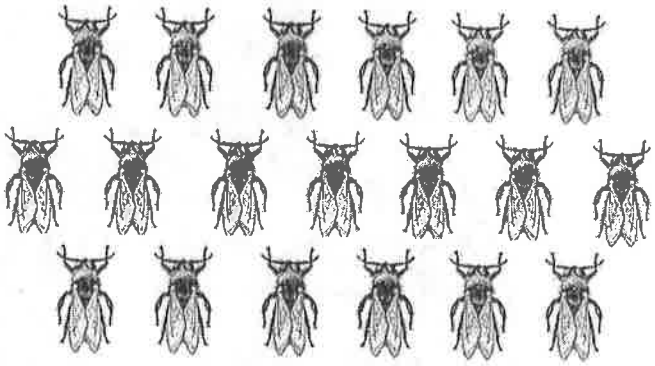

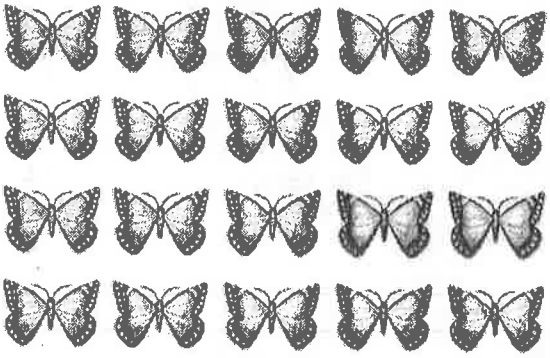

OR

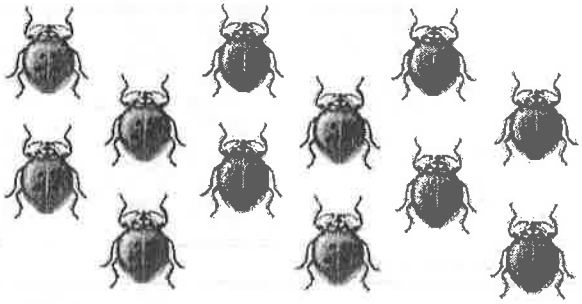